SECTION #3 Due on Wednesday, September 4th at start of class Name:_____

Show your work Box Your Answers Calculators Allowed Simplify All Fractions

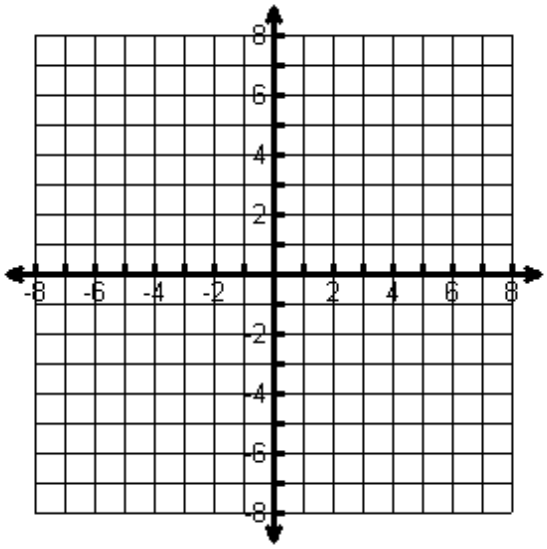

For questions 1-2, graph the two lines given below and find their EXACT point of intersection. You may have to use algebra or your graphing calculator if the intersection is not at integer coordinates.

1) $y = -3x + 2$ and $y = \frac{2}{3}x - 5$

2)

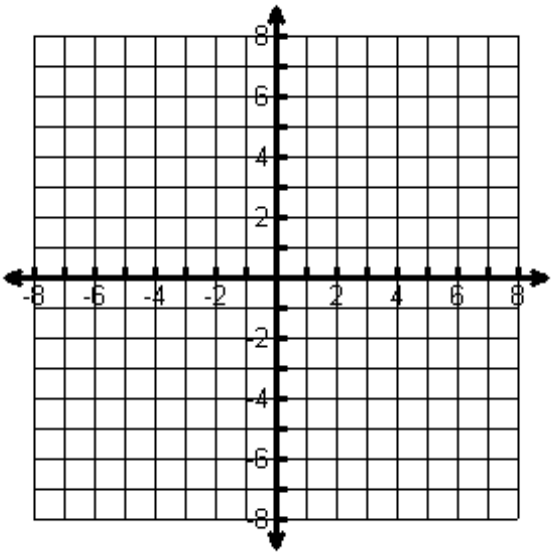

$y - 4 = \frac{1}{2}(x + 3)$ and $2x + 5y = 14$

Solve the systems of equations using substitution or elimination. (find the one point that works in both equations. Remember, there could be 0, 1 or infinite solutions).

3) $6x + 4y = -8$

$y = \frac{1}{2}x + 2$

4) $2x + 5y = 31$

$4x - y = 7$

5) $6x - 4y = 10$

$-9x + 6y = -15$

SECTION #3 **Due on Wednesday, September 4th, at the start of class** **Graded based on correctness**

For questions 6-9, you may solve the system of equations using any method you prefer.

6) $$\begin{aligned} 3x - 4y &= -1 \\ -6x + 8y &= 2 \end{aligned}$$

7) $$\begin{aligned} x + 3y &= -4 \\ 3x + 2y &= 3 \end{aligned}$$

8) $$\begin{aligned} 2x + y &= 5 \\ y + 2x &= 7 \end{aligned}$$

9) $$\begin{aligned} 6x + 8y &= 39 \\ y &= 2x - 2 \end{aligned}$$

10)

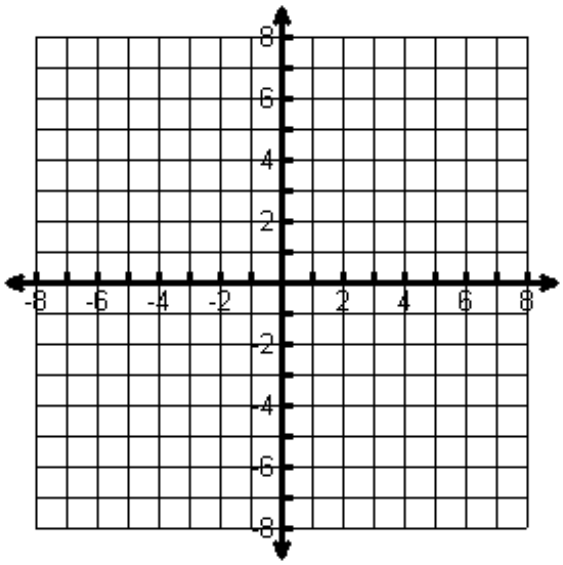

Give an example of system of equations with **no solutions**. Your example can be a graphing example OR you can list two equations that have no solutions.

SECTION #3 **Due on Tuesday, September 4th, at the start of class** **Graded based on correctness**

11)

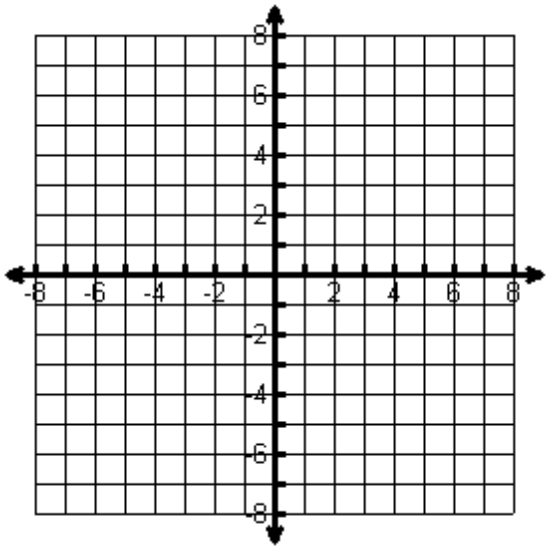

Give an example of system of equations with a solution at $(-2,7)$. You can use the coordinate plane to the right as a guide, but must list two equations that have the point as a solution.

12)

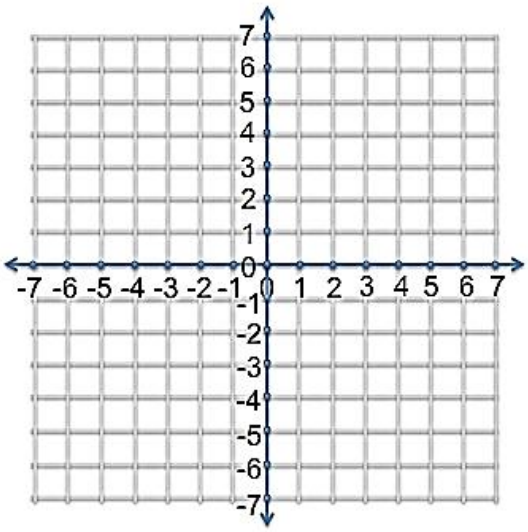

Graph the system of linear inequalities and identify the solution.

$$2x - y > -4$$
$$x \geq 0$$

13)

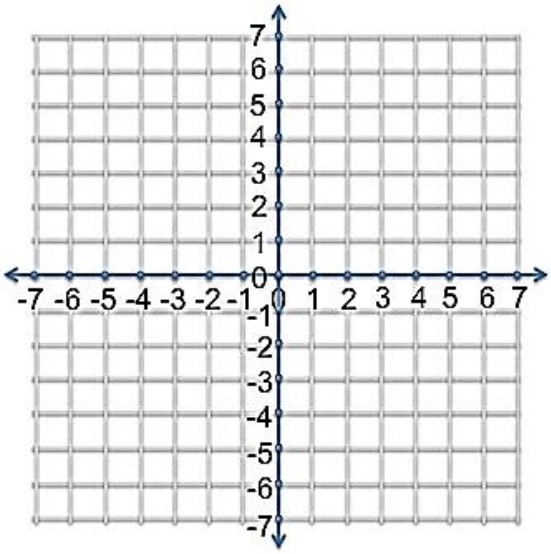

Graph the system of linear inequalities and identify the solution.

$$y > \frac{5}{6}x - 3$$
$$y \geq \frac{-2}{3}x + 4$$